Cut out the boxes. For each problem, use the boxes to measure. Record your work.

1

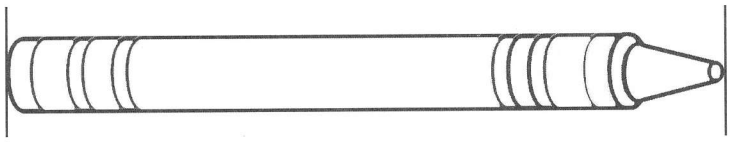

The crayon is about _____ ☐ boxes long.

2

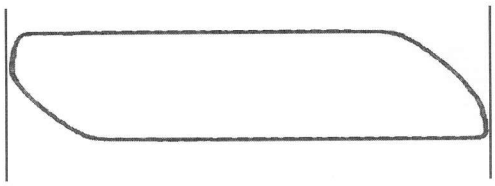

Tthe eraser is about _____ ☐ boxes long.

3

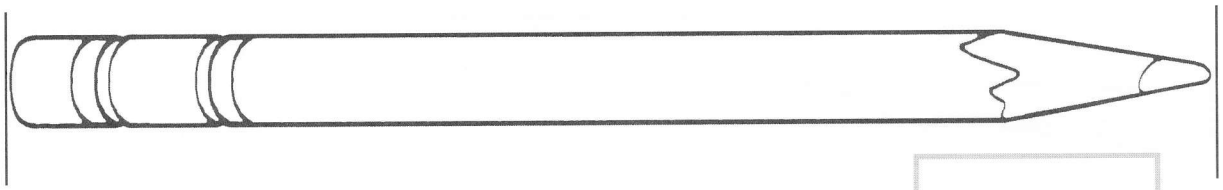

The pencil is about _____ ☐ boxes long.

4

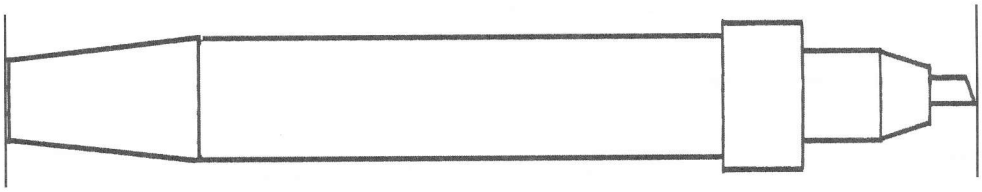

The marker is about _____ ☐ boxes long.

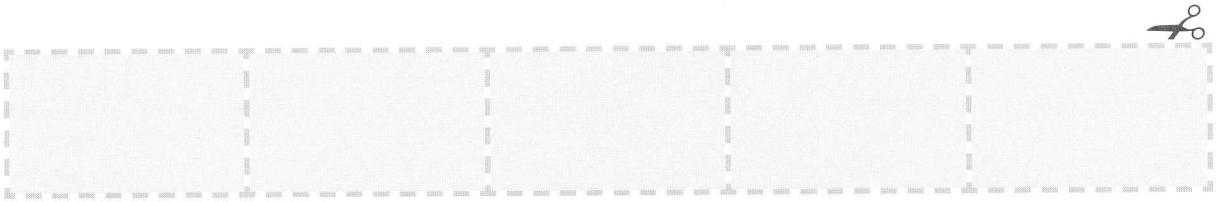

☆ **Circle the item that was the shortest.**

Name _____

Cut out the boxes. For each problem, use the boxes to measure. Record your work.

1

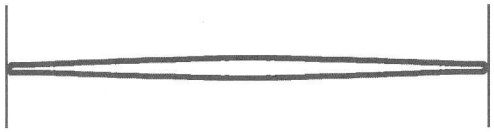

about _____

boxes

2

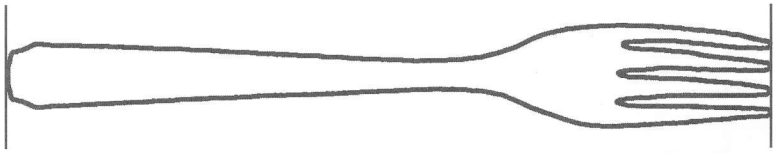

about _____

boxes

3

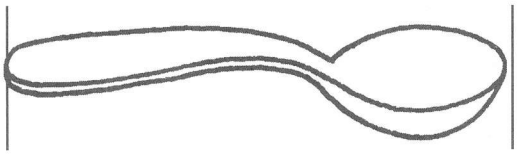

about _____

boxes

4

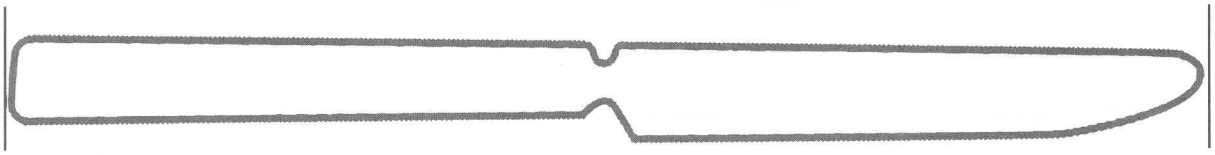

about _____

boxes

☆ **Tell how you used the boxes to measure.**

1MD2

Unit 17 • Common Core Mathematics Grade 1 • ©2012 Newmark Learning, LLC

For each problem, use small 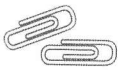 **to measure. Record your work.**
paper clips

1

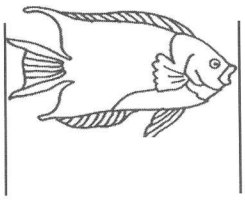

about _____ 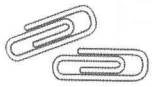 paper clips

2

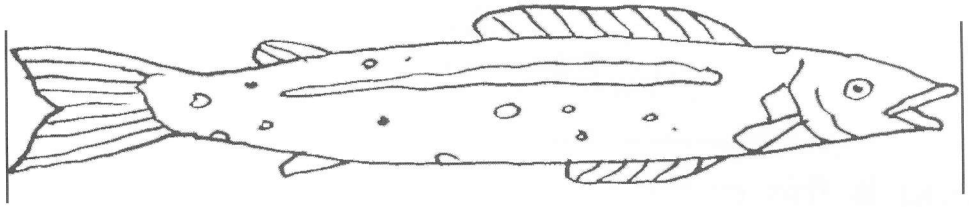

about _____ 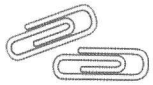 paper clips

3

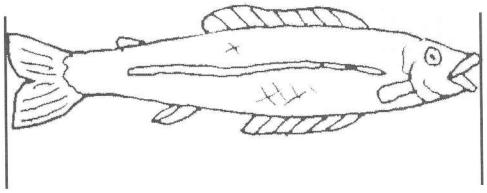

about _____ 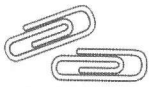 paper clips

4

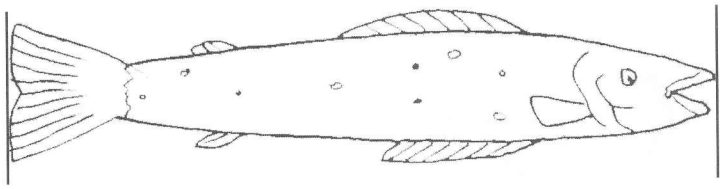

about _____ 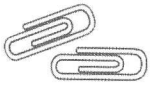 paper clips

☆ **Tell how you used paper clips to measure.**

 Name _____

For each problem, use small 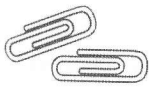 **to measure. Record your work.**

paper clips

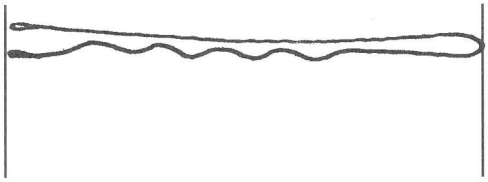

❶ About how long is this hair pin?

about _____ 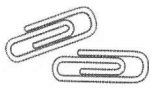

paper clips

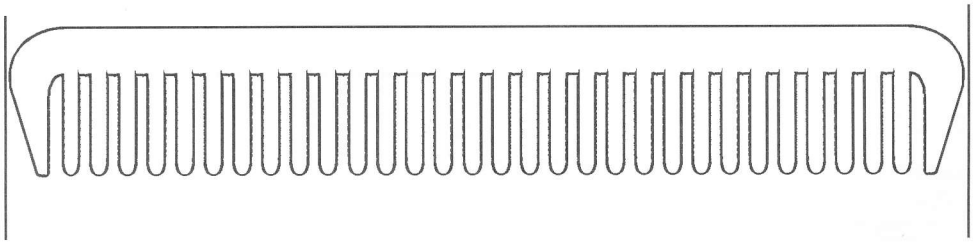

❷ About how long is this comb?

about _____ 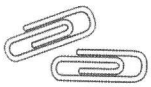

paper clips

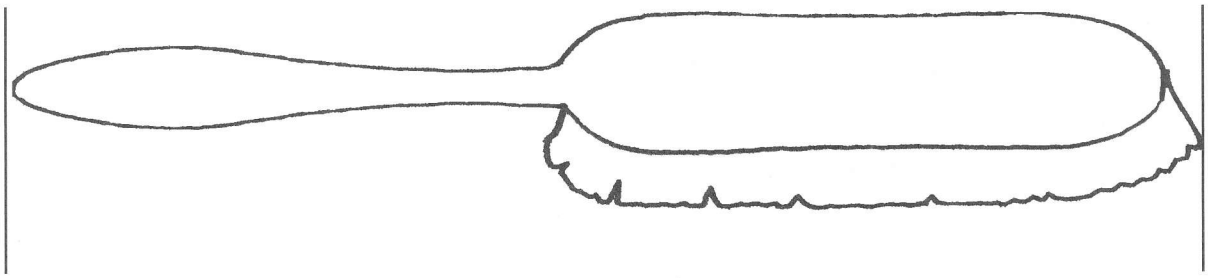

❸ About how long is this brush?

about _____ 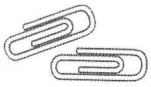

paper clips

1MD2

 ©2012 Newmark Learning, LLC